# Halloween Coordinates

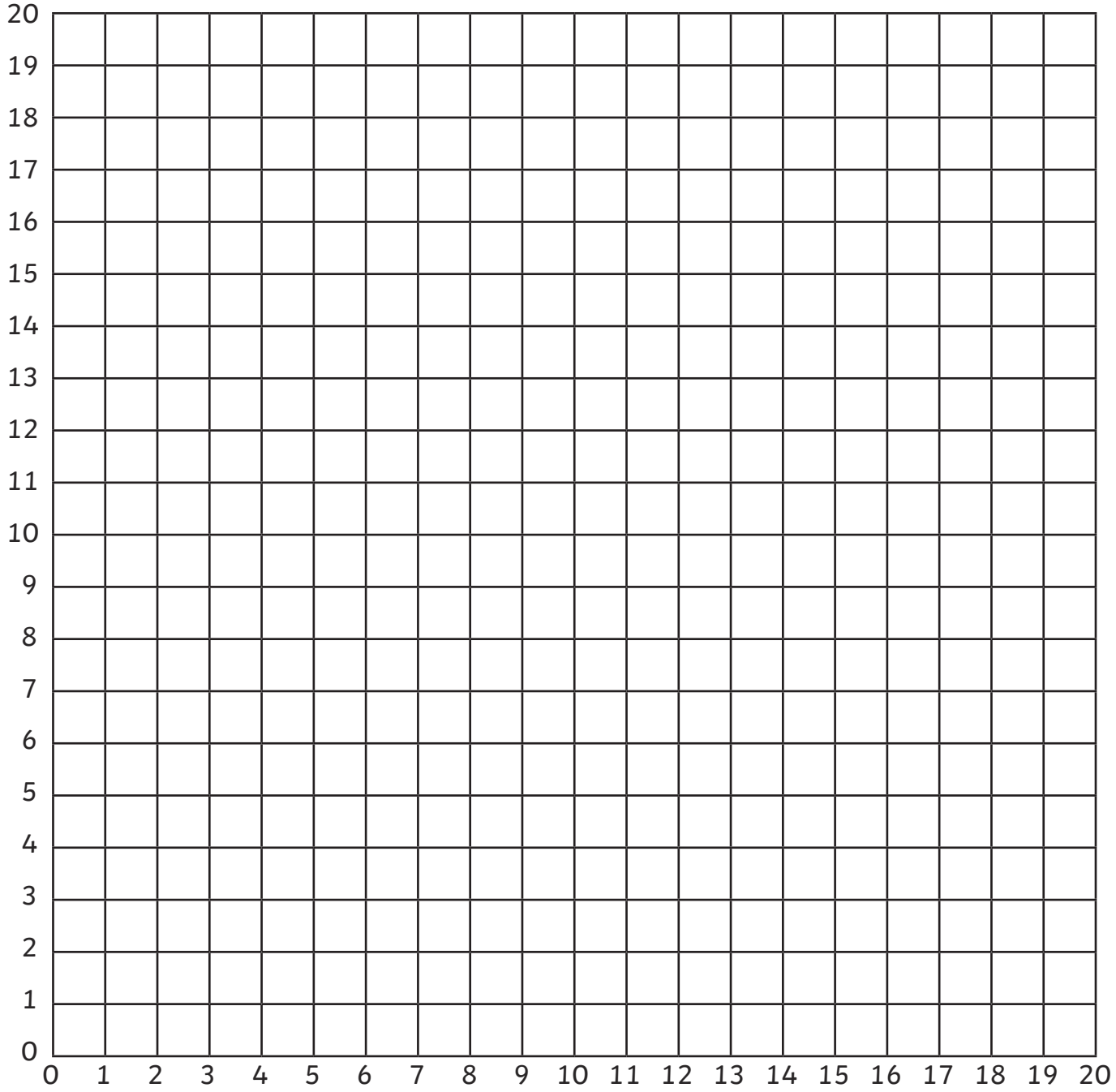

Draw the lines made by these coordinates. Use a different colour for each line. What shape do they make together? _____

**Line 1:** (10, 16) (7, 17) (4, 16) (2, 13) (2, 7) (4, 4) (8, 2) (12, 2) (16, 4) (18, 7) (18, 13) (16, 16) (13, 17) (10, 16)

**Line 2:** (10, 16) (10, 18) (12, 20)

**Line 3:** (6, 12) (7, 14) (8, 12) (6, 12)

**Line 4:** (12, 12) (13, 14) (14, 12) (12, 12)

**Line 5:** (9, 11) (11, 11) (10, 9) (9, 11)

**Line 6:** (5, 8) (7, 7) (7, 5) (9, 7) (10, 5) (11, 7) (13, 5) (13, 7) (15, 8)

# Halloween Coordinates

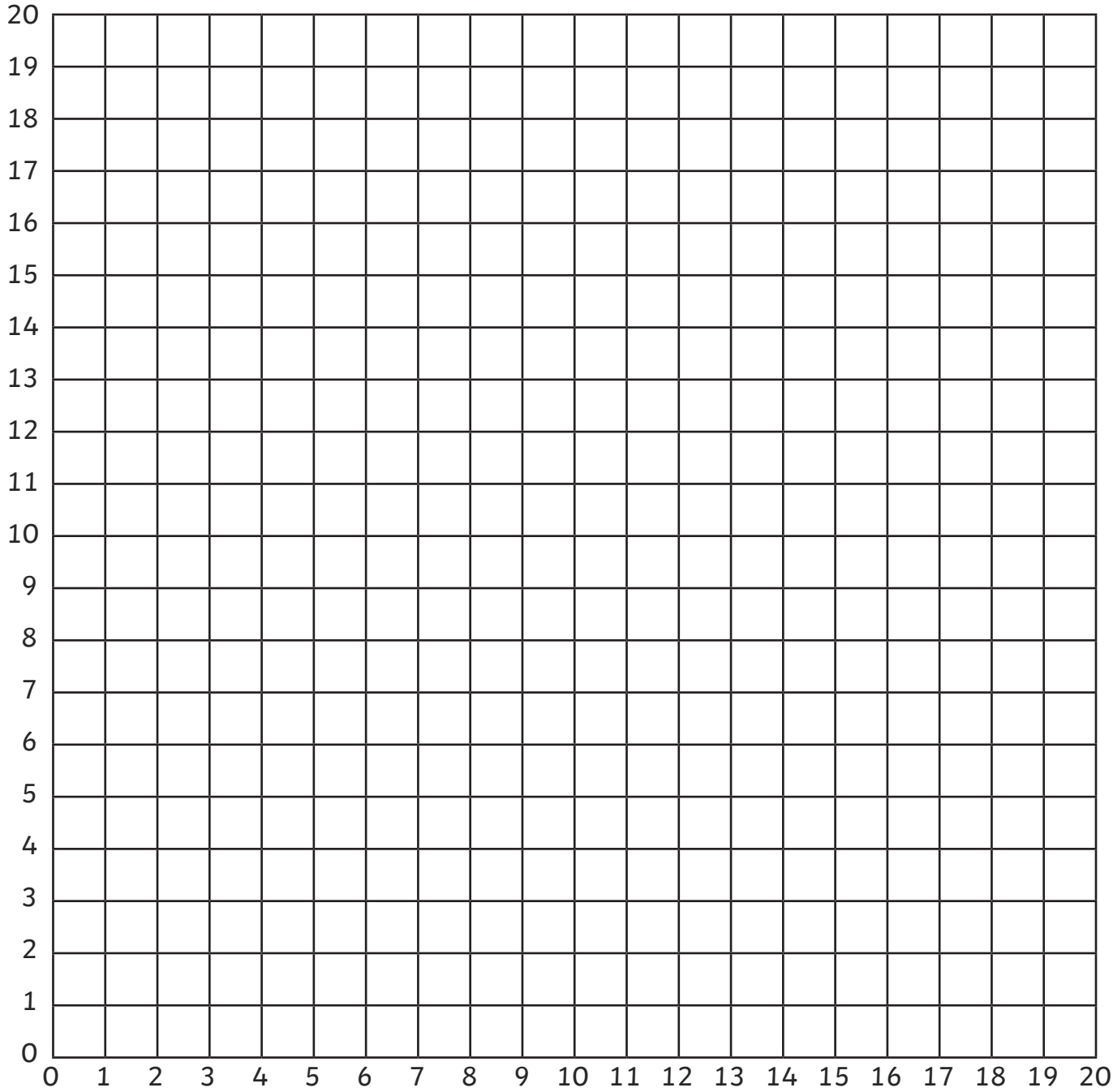

Draw the lines made by these coordinates. Use a different colour for each line. What shape do they make together? _____

**Line 1:** (11, 12) (12, 11) (13, 11) (14, 12) (15, 11) (16, 11) (18, 14) (16, 8) (15, 7) (14, 8) (13, 7) (12, 8) (11, 10)

**Line 2:** (8, 12) (7, 11) (6, 11) (5, 12) (4, 11) (3, 11) (1, 14) (3, 8) (4, 7) (5, 8) (6, 7) (7, 8 ) (8, 10)

**Line 3:** (9, 14) (8, 12) (8, 7) (9, 4) (10, 4) (11, 7) (11, 12) (10, 14) (9, 14)

**Line 4:** (9, 14) (7, 15) (8, 12)

**Line 5:** (10, 14) (12, 15) (11, 12)

**Line 6:** (9, 12)

**Line 7:** (10, 12)

# Halloween Coordinates

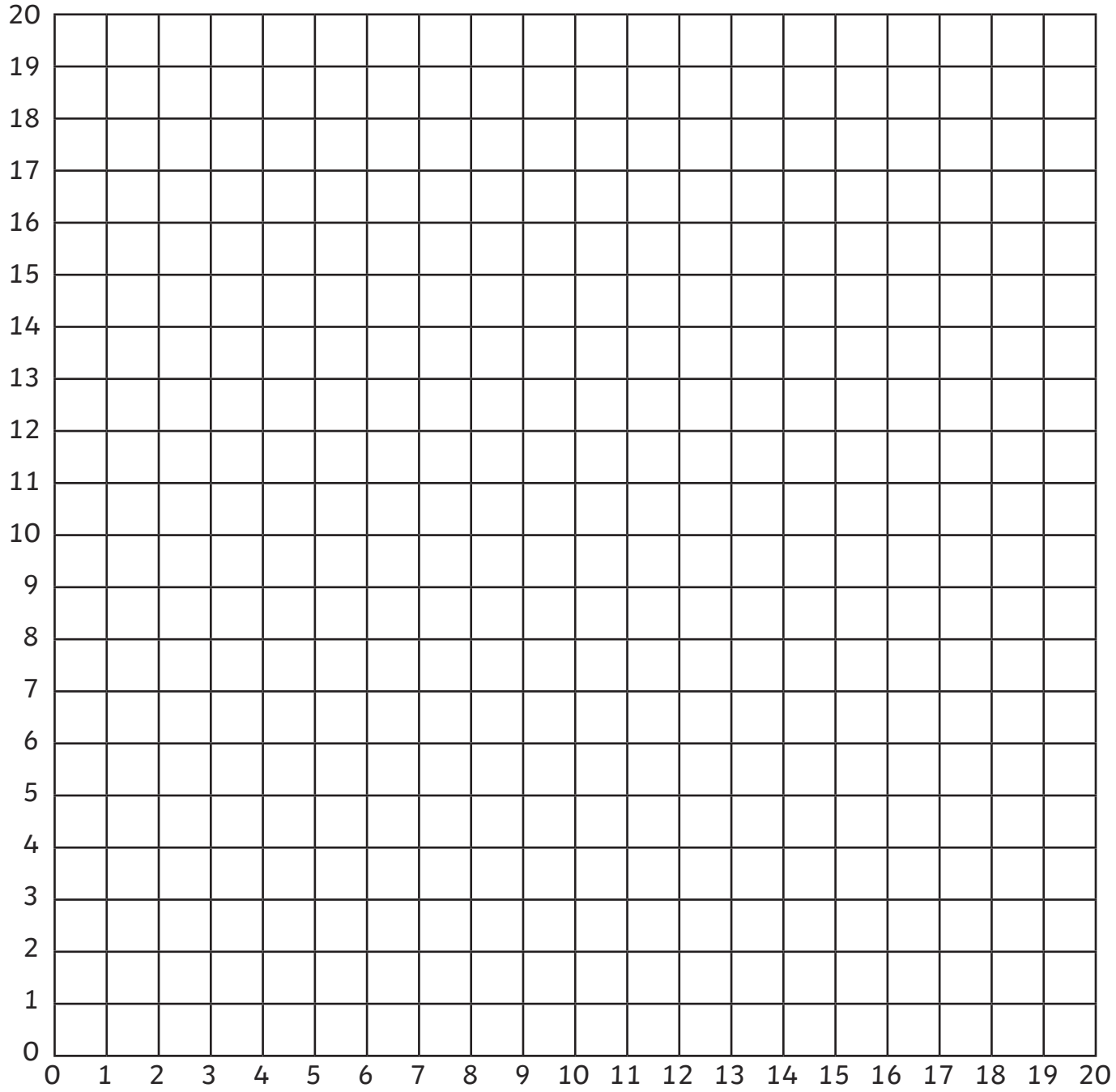

Draw the lines made by these coordinates. Use a different colour for each line. What shape do they make together? _____

**Line 1:** (11, 4) (15, 6) (13, 9) (12, 14) (10, 13) (9,10) (9, 7) (11, 4)
**Line 2:** (13, 5) (15, 4) (16, 3) (17, 6) (16, 6) (16, 5) (15, 6)
**Line 3:** (18, 12) (13, 9)
**Line 4:** (9, 7) (5, 5) (2 ,6) (4, 5) (2, 4) (4, 4) (3, 2) (4, 3) (4, 1) (5, 5)
**Line 5:** (13, 18) (7, 15) (9, 16) (7, 18) (4, 18) (8, 20) (11, 17)
**Line 6:** (11, 17) (12, 16) (13, 15) (12, 15) (12, 14)
**Line 7:** (9, 16) (9, 15) (10, 13)
**Line 8:** (11, 16)
**Line 9:** (11, 11) (15, 10) (16, 10) (15, 11) (12, 12)

# Halloween Coordinates

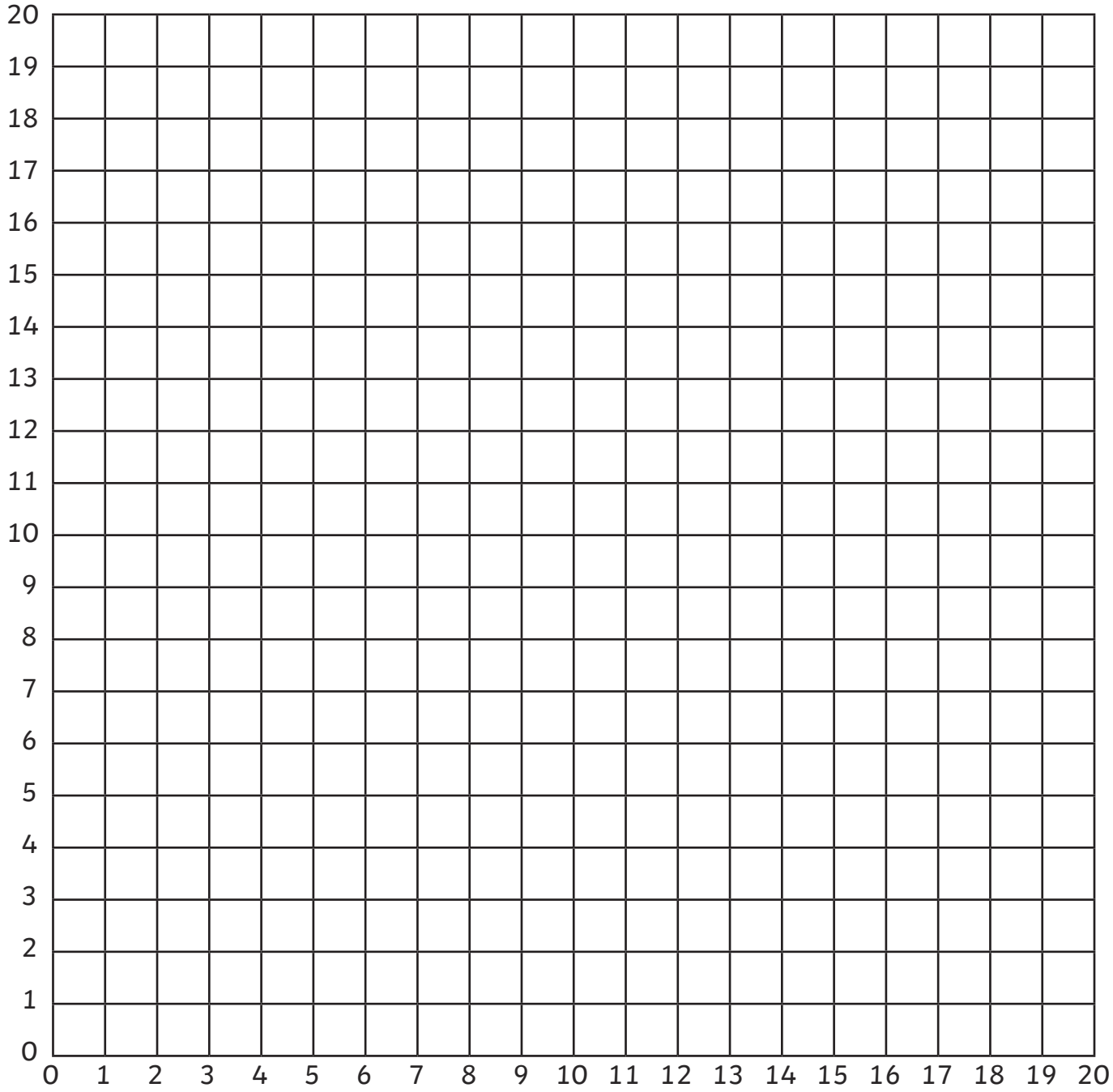

Draw the lines made by these coordinates. Use a different colour for each line. What shape do they make together? _____

**Line 1:** (0, 16) (2, 16) (4, 18) (4, 20)
**Line 2:** (0, 12) (4, 12) (8, 16) (8, 20)
**Line 3:** (0, 8) (6, 8) (12, 14) (12, 20)
**Line 4:** (0, 4) (8, 4) (16, 12) (16, 20)
**Line 5:** (0, 20) (2, 16) (4, 12) (6, 8) (8, 4)
**Line 6:** (0, 20) (4, 18) (8, 16) (12, 14) (16, 12)

# Halloween Coordinates **Answers**

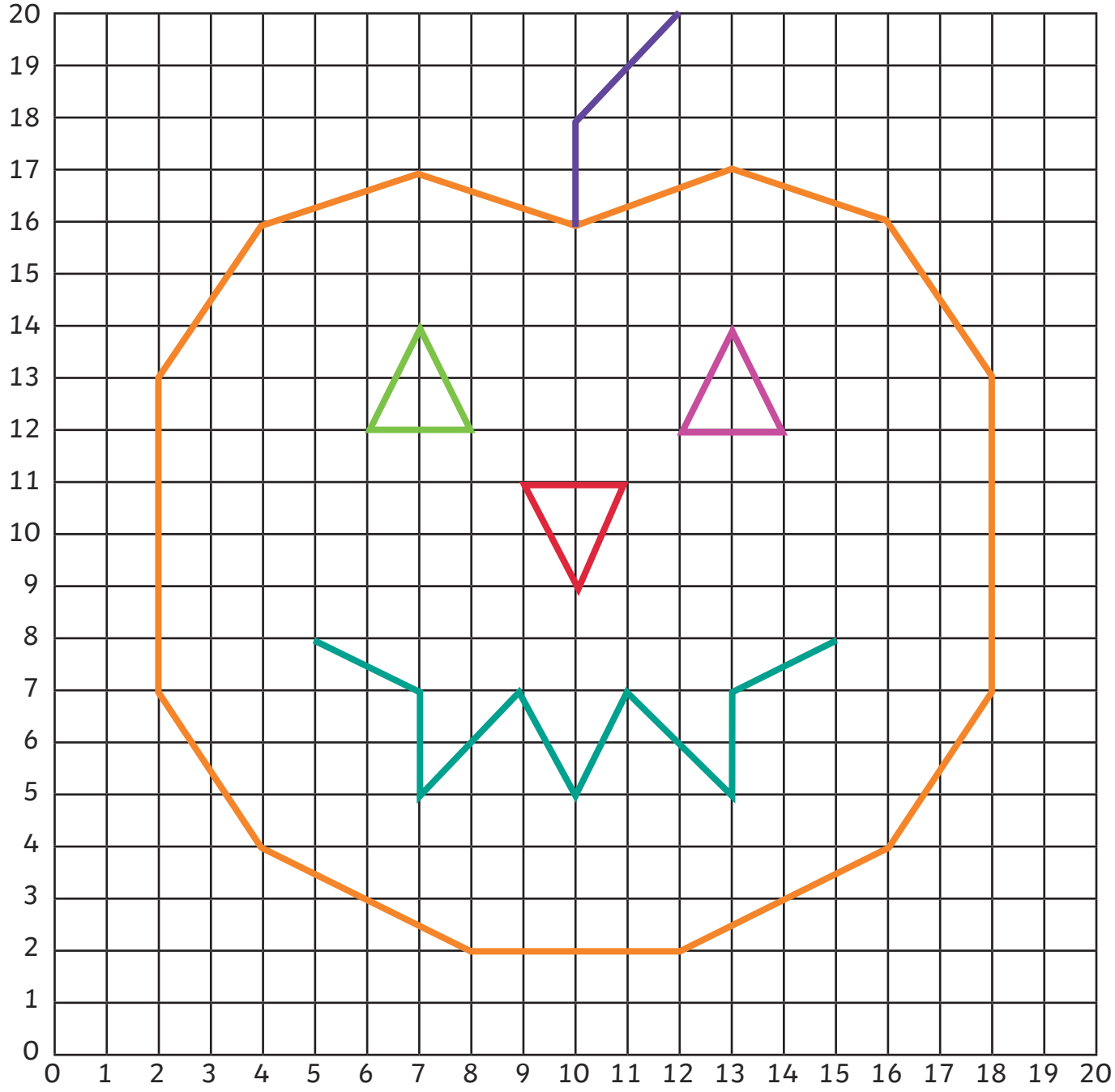

Draw the lines made by these coordinates. Use a different colour for each line. What shape do they make together? _____

**Line 1:** (10, 16) (7, 17) (4, 16) (2, 13) (2, 7) (4, 4) (8, 2) (12, 2) (16, 4) (18, 7) (18, 13) (16, 16) (13, 17) (10, 16)

**Line 2:** (10, 16) (10, 18) (12, 20)

**Line 3:** (6, 12) (7, 14) (8, 12) (6, 12)

**Line 4:** (12, 12) (13, 14) (14, 12) (12, 12)

**Line 5:** (9, 11) (11, 11) (10, 9) (9, 11)

**Line 6:** (5, 8) (7, 7) (7, 5) (9, 7) (10, 5) (11, 7) (13, 5) (13, 7) (15, 8)

# Halloween Coordinates **Answers**

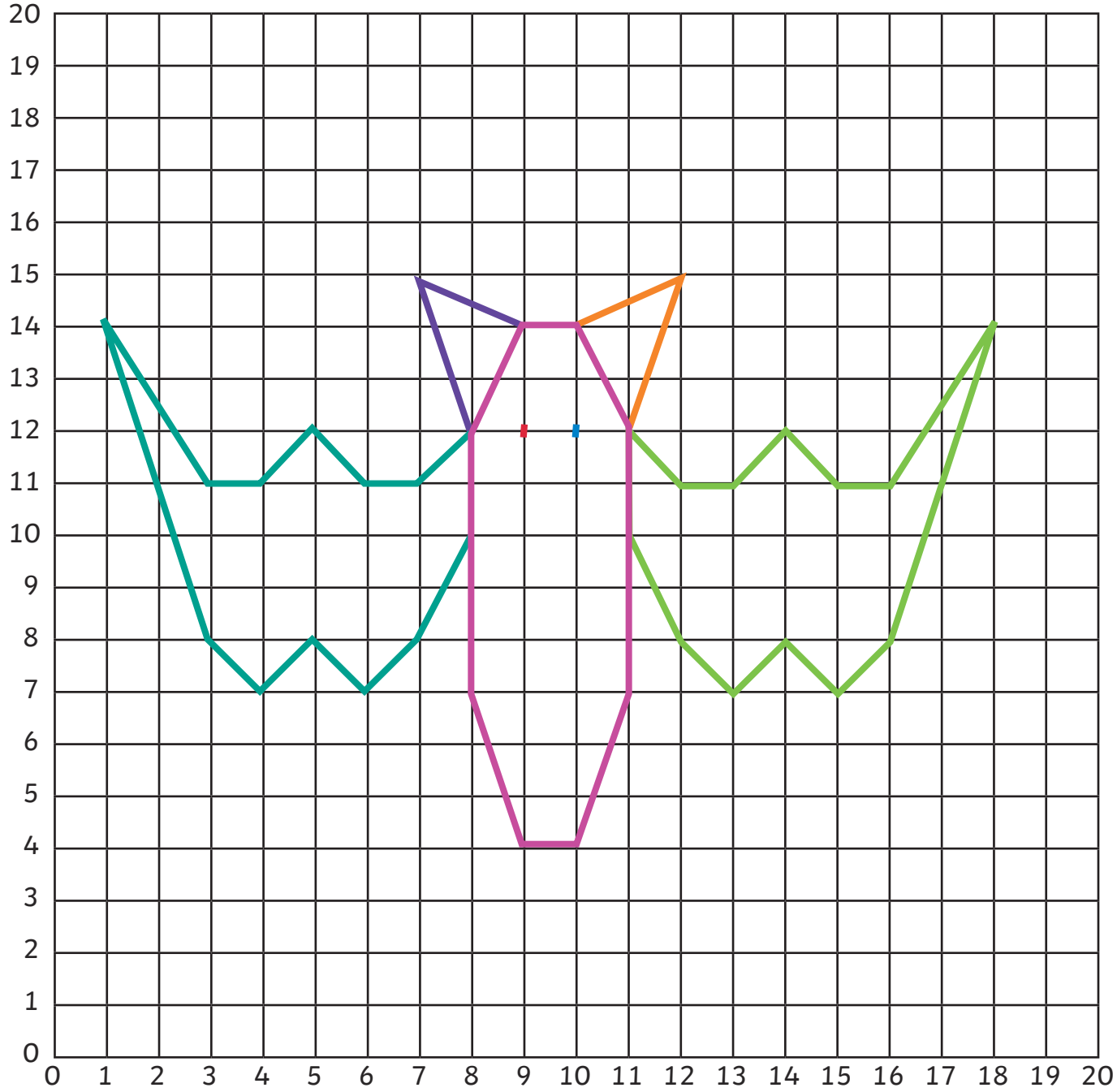

Draw the lines made by these coordinates. Use a different colour for each line. What shape do they make together? _____

**Line 1:** (11, 12) (12, 11) (13, 11) (14, 12) (15, 11) (16, 11) (18, 14) (16, 8) (15, 7) (14, 8) (13, 7) (12, 8) (11, 10)

**Line 2:** (8, 12) (7, 11) (6, 11) (5, 12) (4, 11) (3, 11) (1, 14) (3, 8) (4, 7) (5, 8) (6, 7) (7, 8 ) (8, 10)

**Line 3:** (9, 14) (8, 12) (8, 7) (9, 4) (10, 4) (11, 7) (11, 12) (10, 14) (9, 14)

**Line 4:** (9, 14) (7, 15) (8, 12)

**Line 5:** (10, 14) (12, 15) (11, 12)

**Line 6:** (9, 12)

**Line 7:** (10, 12)

# Halloween Coordinates **Answers**

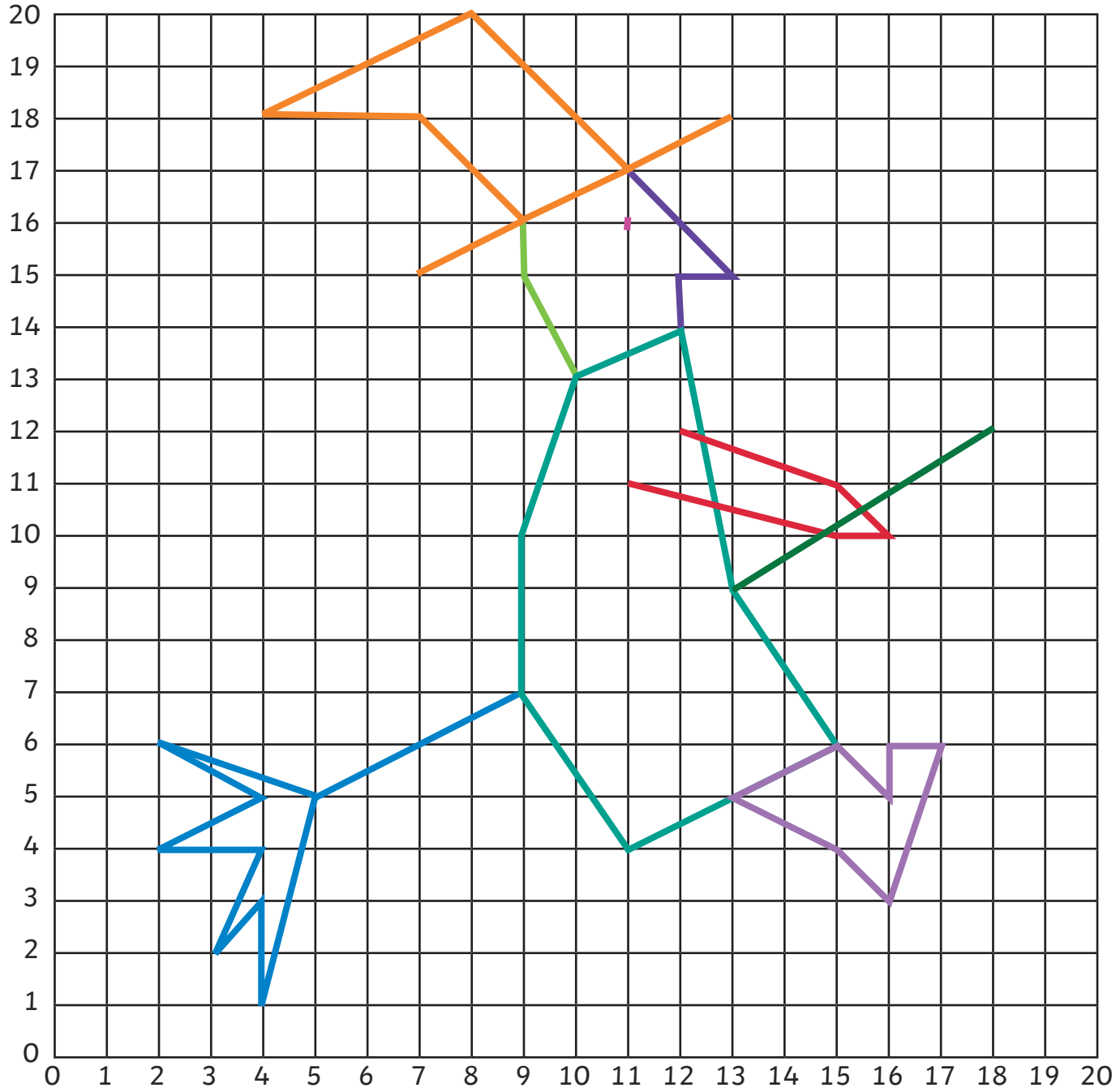

Draw the lines made by these coordinates. Use a different colour for each line. What shape do they make together? _____

**Line 1:** (11, 4) (15, 6) (13, 9) (12, 14) (10, 13) (9,10) (9, 7) (11, 4)
**Line 2:** (13, 5) (15, 4) (16, 3) (17, 6) (16, 6) (16, 5) (15, 6)
**Line 3:** (18, 12) (13, 9)
**Line 4:** (9, 7) (5, 5) (2 ,6) (4, 5) (2, 4) (4, 4) (3, 2) (4, 3) (4, 1) (5, 5)
**Line 5:** (13, 18) (7, 15) (9, 16) (7, 18) (4, 18) (8, 20) (11, 17)
**Line 6:** (11, 17) (12, 16) (13, 15) (12, 15) (12, 14)
**Line 7:** (9, 16) (9, 15) (10, 13)
**Line 8:** (11, 16)
**Line 9:** (11, 11) (15, 10) (16, 10) (15, 11) (12, 12)

# Halloween Coordinates **Answers**

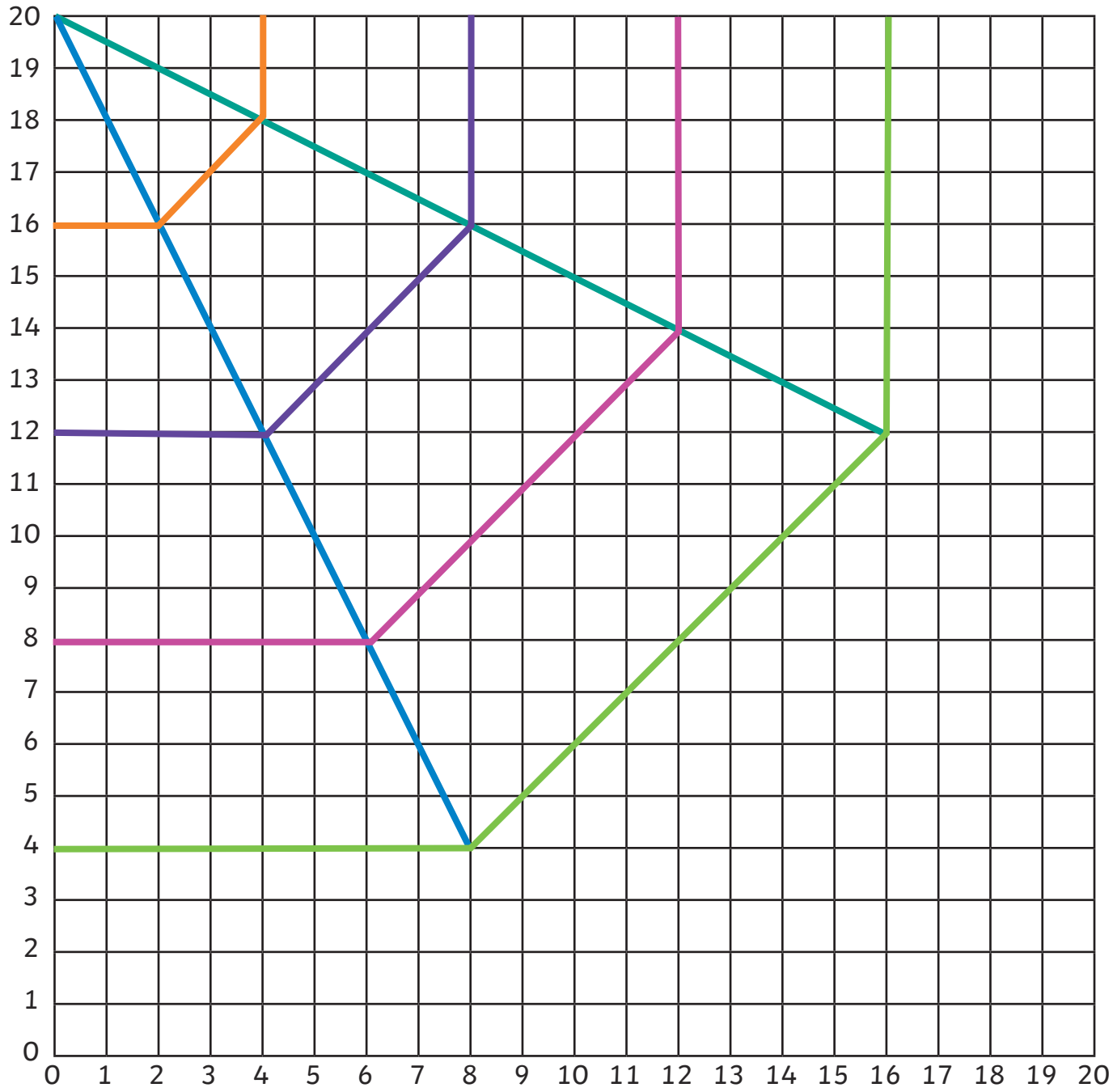

Draw the lines made by these coordinates. Use a different colour for each line. What shape do they make together? _____

**Line 1:** (0, 16) (2, 16) (4, 18) (4, 20)
**Line 2:** (0, 12) (4, 12) (8, 16) (8, 20)
**Line 3:** (0, 8) (6, 8) (12, 14) (12, 20)
**Line 4:** (0, 4) (8, 4) (16, 12) (16, 20)
**Line 5:** (0, 20) (2, 16) (4, 12) (6, 8) (8, 4)
**Line 6:** (0, 20) (4, 18) (8, 16) (12, 14) (16, 12)